EDUCATION ACTIVITY PACK

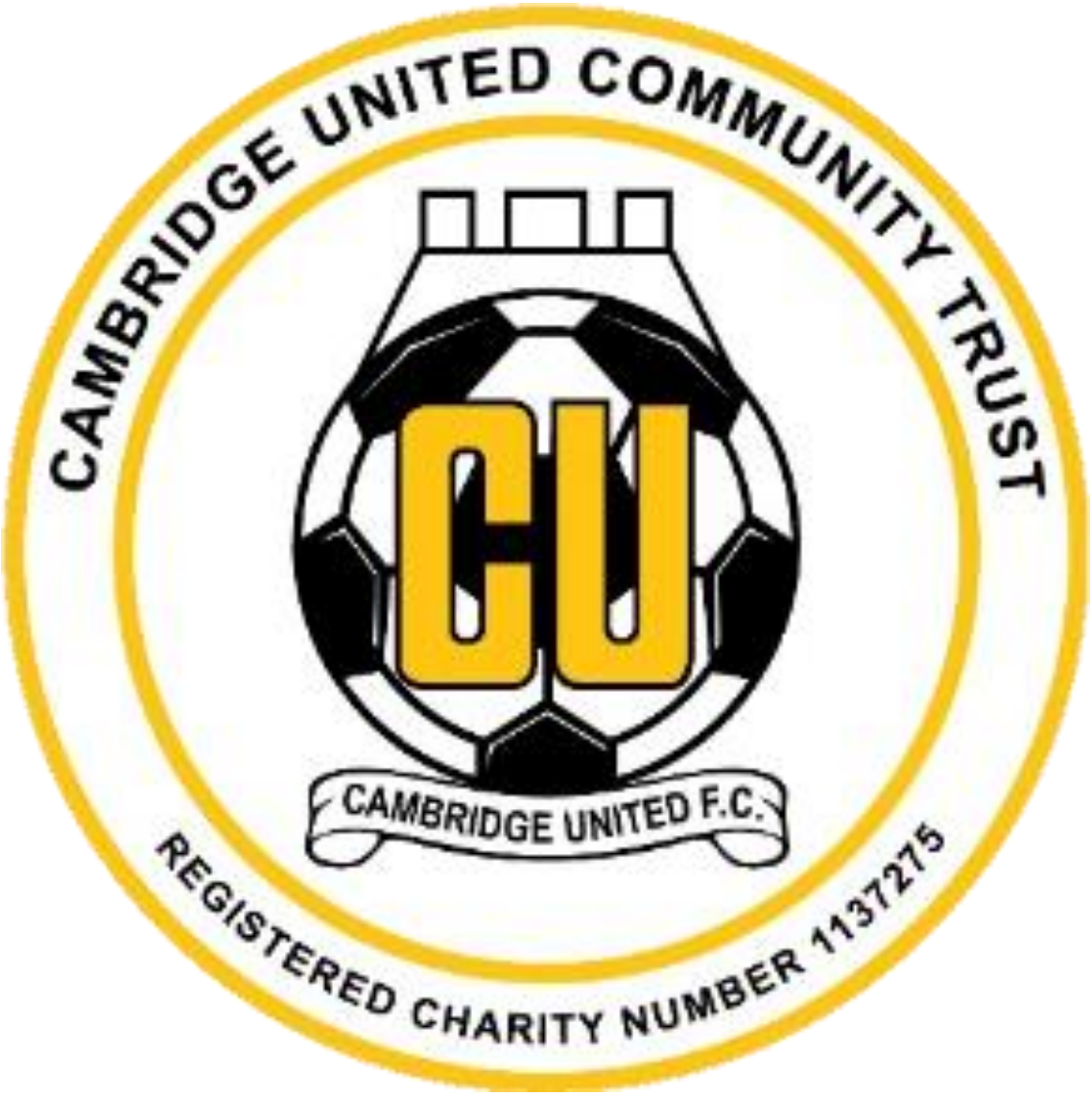

AGES 8-9

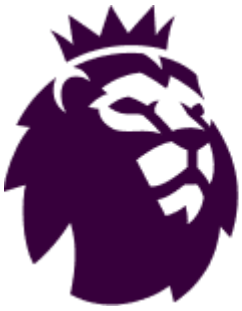

Premier League
Primary Stars

Writing – a poem about 'ambition'

See www.plprimarystars.com/resources/ambition-poetry-competition-ks1 for guidance

My poem:

Now tell us about you.

Your first name, and the first letter of your surname	
What year are you in and how old are you?	
Who is your teacher?	
What is the name of your school?	

Write a letter to your favourite football player

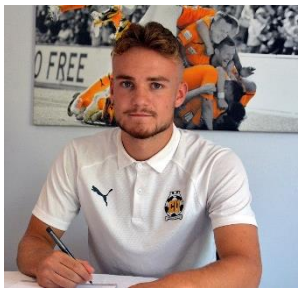

Things you could include:

- Tell them about yourself
- What questions could you ask them?
- What do you like most about them?
- What is your favourite moment from that player?
- If you could spend a day with them what would you do?

Reading

Have a read of the match report below and tick true or false for each statement

Harry Darling on target in fourth successive U's win

Cambridge United served up another dramatic fightback at the Abbey, as they came from behind against Bradford City to win 2-1 and extend their victorious run to four in League Two.

Playing against a hefty wind in the first half, United had to soak up early pressure from the Bantams with Shay McCarten testing Callum Burton on ten minutes, and the U's keeper doing excellently to keep hold of the 20 yard effort that had hopped off the turf.

The deadlock was broken on 17 minutes when a half clearance by Harrison Dunk fell to Jake Reeves and the Bradford captain's shot from 25 yards took a big deflection on its way past Burton.

Cambridge rallied well however and finished the half the stronger of the two sides. Paul Mullin didn't hesitate in letting fly from an angle which Bradford's keeper palmed high into the air on 39 minutes. And moments before the break Paul Lewis glanced a header off target from six yards, when the midfielder stretched out to make contact on an out-swinging corner by Leon Davies.

Mullin harried the Bradford back four well in the early stages of the second half, laying off a pass to Leon Davies who added a touch too much power on a shot in the 52nd minute which was just over O'Donnell's cross bar.

Leon Davies saw a ball agonisingly taken off his head at the last moment with the youngster looking certain to pile in an equaliser from another Dunk cross on the hour. He then played a key role as United barraged Bradford with deliveries into the area, but the ball just would not sit for the U's.

El-Mizouni caused the Bantams all sorts of problems during his stint on the field and a chance delivery into the area five minutes from time, finally fell sweetly enough for Harry Darling to rifle home an equaliser and score his second goal of the season.

From there the U's downright refused to settle for a point, and got their rewards during five minutes of stoppage time. The three subs combined, with El-Mizouni and Carruthers linking in the build up and the latter firing a cross into Knibbs who brushed home the winner in typical poacher's style.

Statement	True	False
Cambridge United lost to Bradford City		
Bradford started the game better		
The Bradford player's shot hit a player before it went in the goal		
Harry Darling has now scored 3 goals this season		
Carruthers made the assist for the winning goal		

Reading: Article Challenge

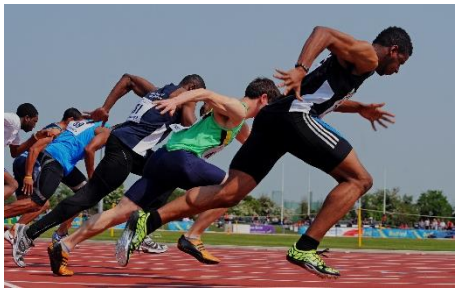

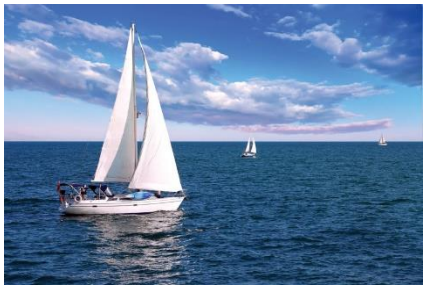

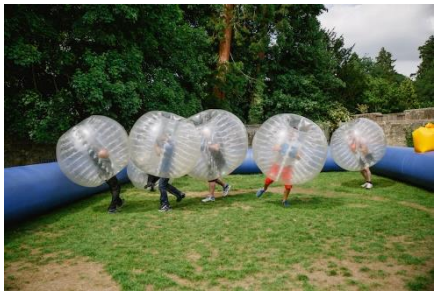

Find and read an article for sports that cover every letter of the alphabet, we've started you off!

A	**Athletics**	**N**	
B		**O**	
C		**P**	
D		**Q**	
E		**R**	
F	**Football**	**S**	
G		**T**	
H		**U**	
I		**V**	
J		**W**	
K		**X**	
L		**Y**	**Yachting**
M		**Z**	**Zorbing**

Maths

The tournament!!

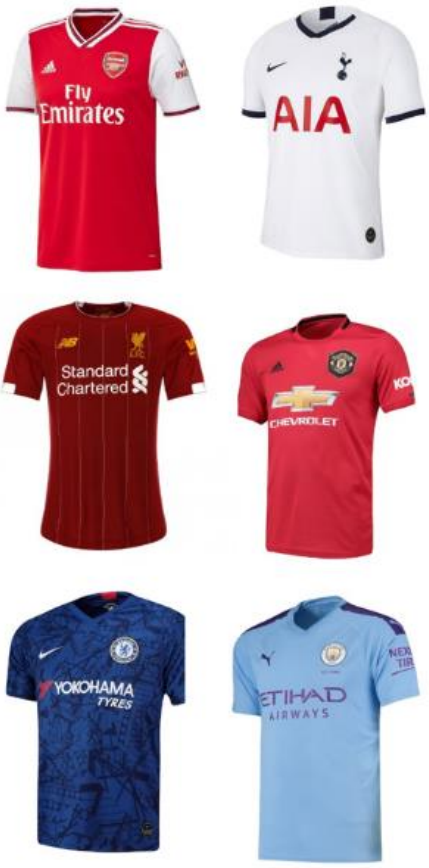

A special football tournament is created which has 6 teams.

In each team there are 5 players.

15 players scored a goal in the tournament.

Questions

1. How many players did not score a goal?
2. Which statement is correct – tick the box

A quarter of the players scored a goal ☐

Half of the players scored a goal ☐

All players scored a goal ☐

Three quarters of the players scored a goal ☐

Maths

The football pitch!

Here is a green football pitch.

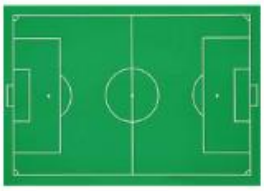

The blue football pitch is four times as long.

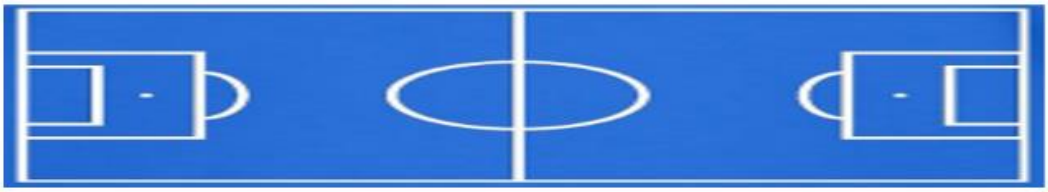

The pitches are joined end to end.

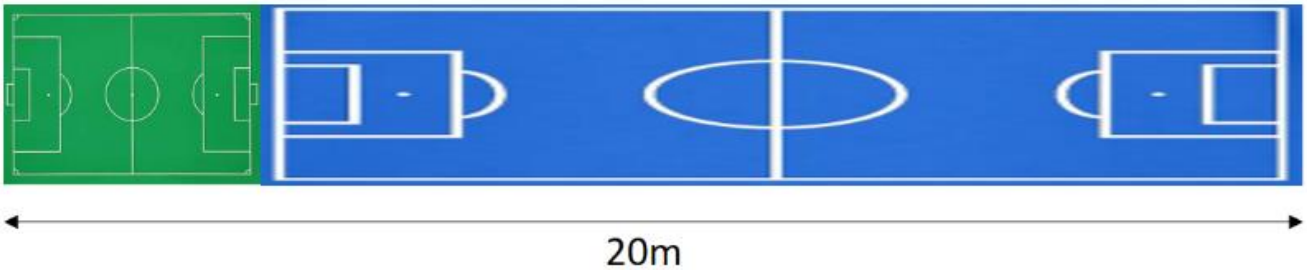

How long is the green pitch?
How long is the blue pitch?

Maths

Van Dijk's Kit Dilemma

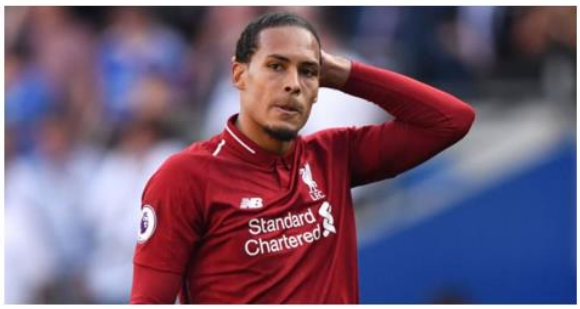

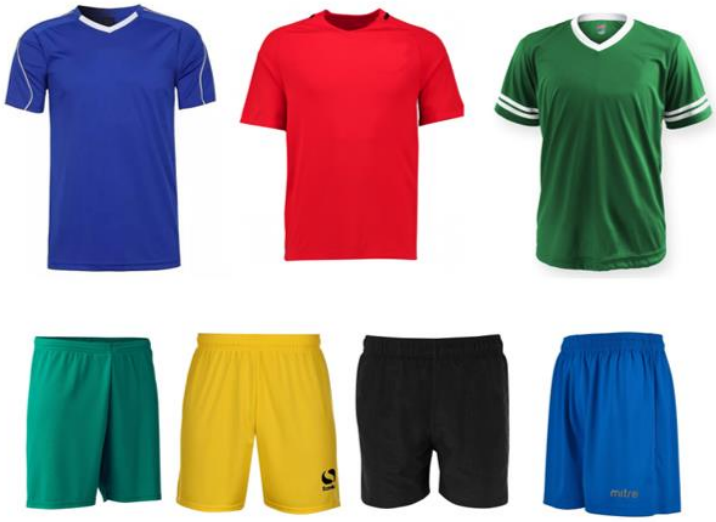

Virgil has 3 T-shirts and 4 shorts. Complete the table to show how many different kits he can make.

T-Shirt	Shorts
Blue	Green
Blue	Yellow
Blue	Black
Blue	Blue

Maths

The Sports Shop

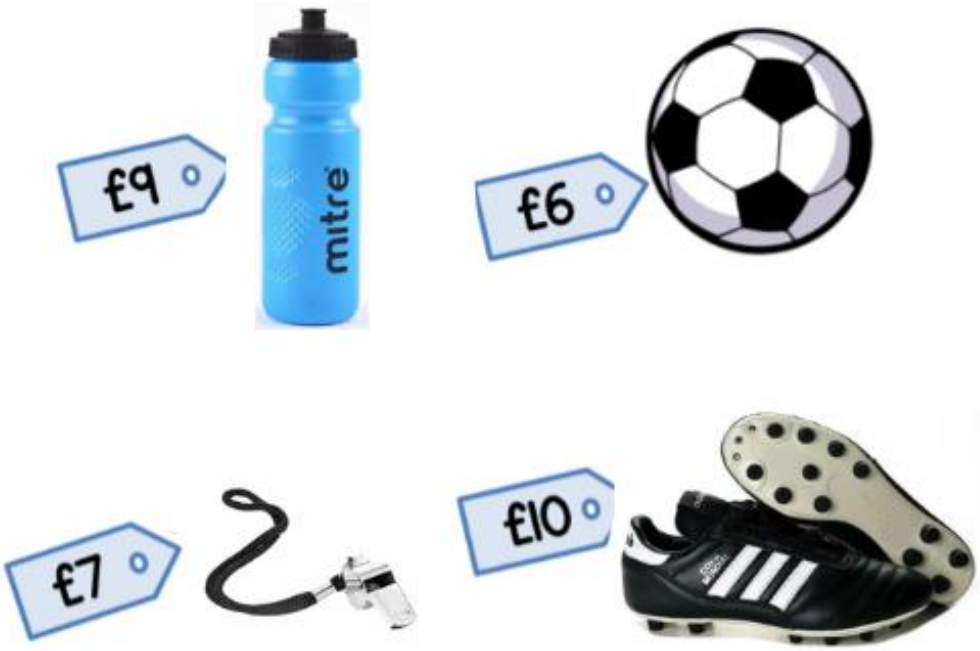

These items are sold in a shop.

Ray buys three items.

Two of them were the same item.

He spent £23

Which items does he buy?

Maths

Getting to the stadium

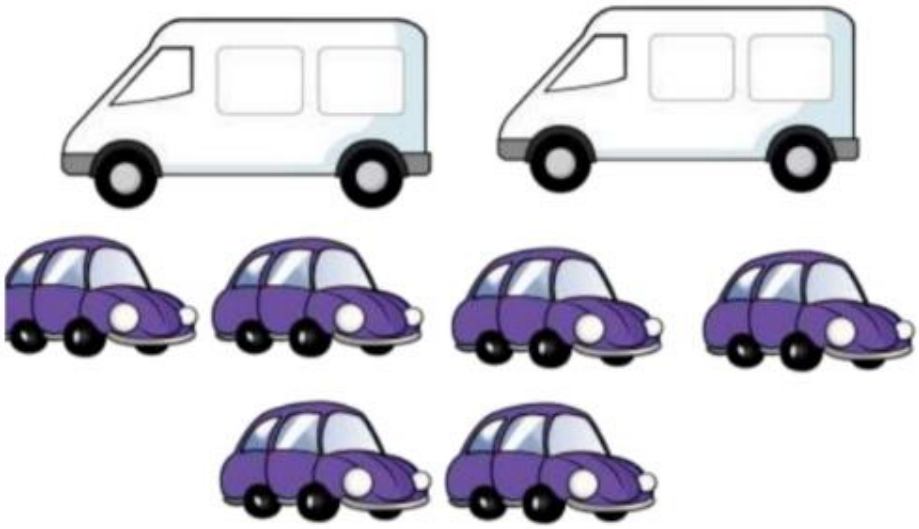

62 people are going to a football game.

They can travel in a bus or car.

- A car can hold 5 people.
- A bus can hold 15 people.

They plan to use 6 cars and 2 buses.

Can they all travel to the game?

Maths

Club Badge

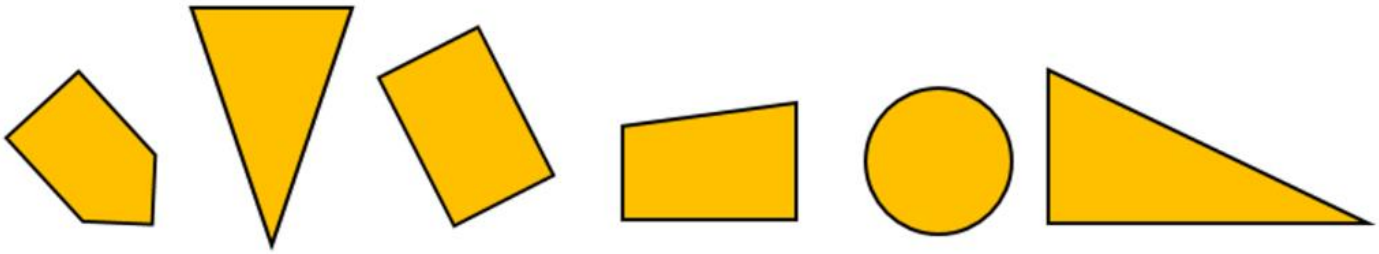

We are thinking of designing a new club badge but want to know how many right angles different shapes have before choosing.

Sort these shapes based on the number of right angles they have. Record your answer in a table.

Maths

You chose the signings!

- You have £50,000 to spend
- You need to buy **one** goalkeeper, **two** defenders, **two** midfielders and **one** striker
- You can't go over the budget
- How close can you get to spending all £50,000? There is one combination to spend exactly £50,000. Can you find it?

Goalkeeper	Cost
Allison Becker	£8,758
Nick Pope	£6,019
Tim Krul	£2,100

Defender	Cost
Virgil Van Dijk	£12,086
Harry Maguire	£9,833
Ben Chilwell	£7,999
Gary Cahill	£3,411

Midfielder	Cost
Kevin De Bruyne	£12,877
Son Heung-min	£11,867
Declan Rice	£5,632
Ryan Fraser	£2,313

Striker	Cost
P-E Aubameyang	£10,499
Marcus Rashford	£9,999
Olivier Giroud	£7,633

My team

Position	Signing	Cost
Goalkeeper		
Defender		
Defender		
Midfielder		
Midfielder		
Striker		
Total cost		

Maths

How much does a football cost?

Ronaldo buys these items and it costs him 30 pounds.

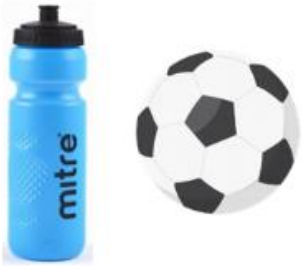

Messi buys these items and it costs him 42 pounds.

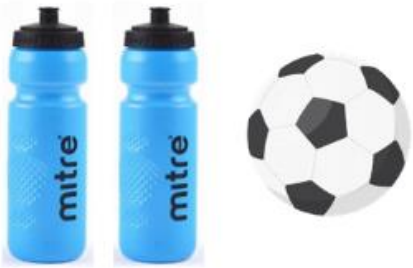

How much does a football cost?

PSHE

Here is a list of challenges to complete with others at home

Get a photo of…	Complete (tick)
You exercising with your pet (or a teddy/toy if you don't have a pet)	
You having a serious staring competition with a family member	
You helping your parents with some housework	
You making or helping to make lunch for your family	
You in mid-air (be creative)	
Your whole household looking serious but you with a huge smile	
You and your household in fancy dress	
You holding a nice drawing that you could show to family that do not live at your house	
Something that you have built or created using cardboard	
You and your household singing, dancing or playing musical instruments together	

PSHE

'Teamwork'

What does it take to work well in a team (Name all the things you can think of)

Why are all these things important in team sports? (Again, write all these things down)

Now pick a team/player who you think shows these qualities and research them by creating a fact file with a picture of them in the box. See if you can find any examples of them using these qualities either on or off the pitch.

My team/player is _____

Their best teamwork qualities are _____

_____

_____

Some examples of when they used these qualities are

_____

_____

_____

_____

Art

Create your own design for our Cambridge United kit

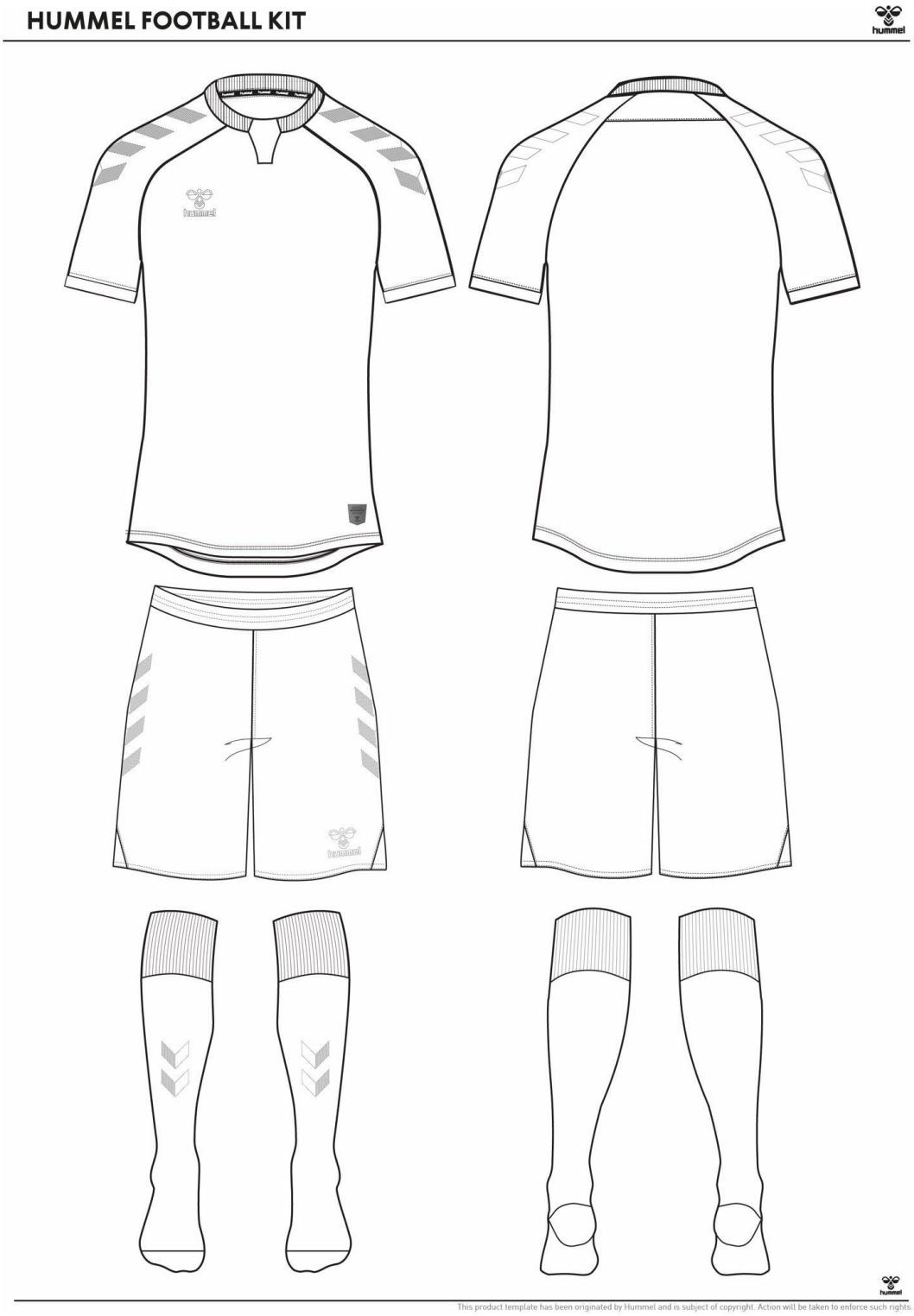

Science

Make a football team of animals. Why have you chosen each animal for each position?

My striker is a

Because

My striker is a

Because

My winger is a

Because

My centre mid is a

Because

My centre mid is a

Because

My winger is a

Because

My full back is a

Because

My centre back is a

Because

My centre back is a

Because

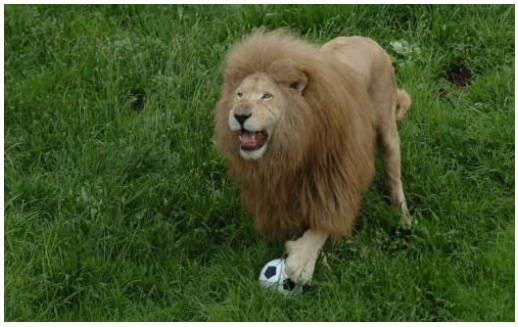

My full back is a

Because

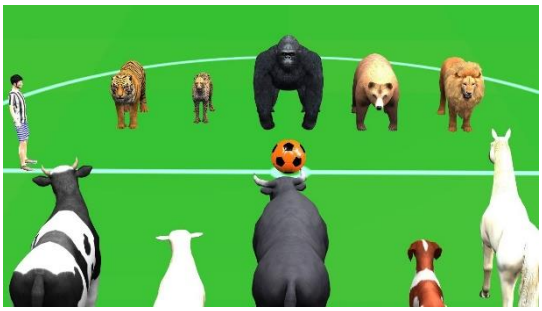

My goalkeeper is a

Because

PE

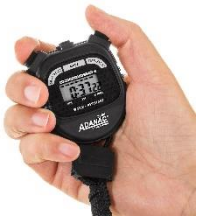

How many can you do in a minute?

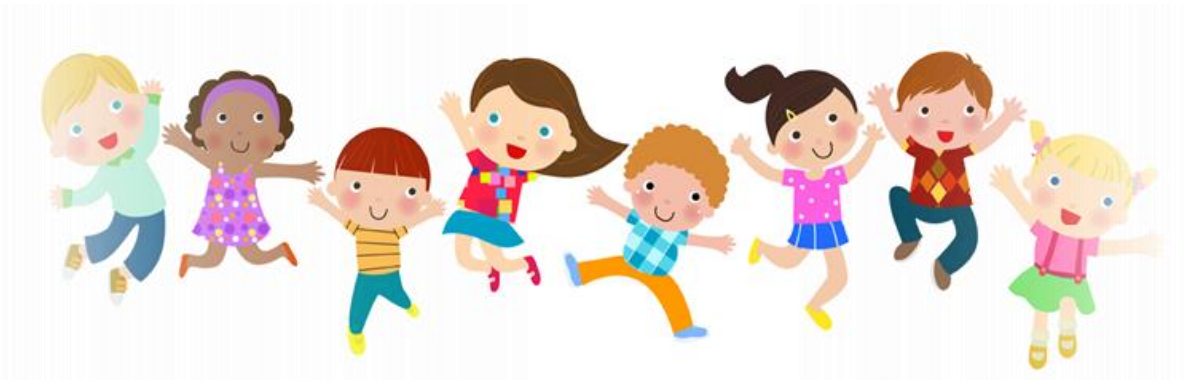

Get somebody to time you, record your score then practise for 1 week and see how much you've improved.

Activity	First attempt score	When and how much will you practise?	Score after 1 week of practise
Star jumps			
Burpees (lay down, stand up, jump, repeat)			
Frog jumps			
Toe taps			
High knees			

History

Research project about the invention of football

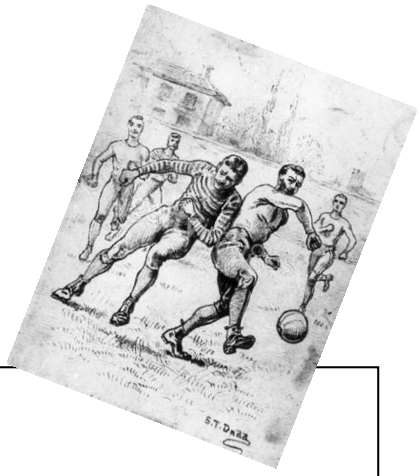

When did this happen?

Where did this happen?

How did this happen?

Who helped to make this happen?

Why do you think that football has changed a lot in some aspects and stayed the same in others?

Geography

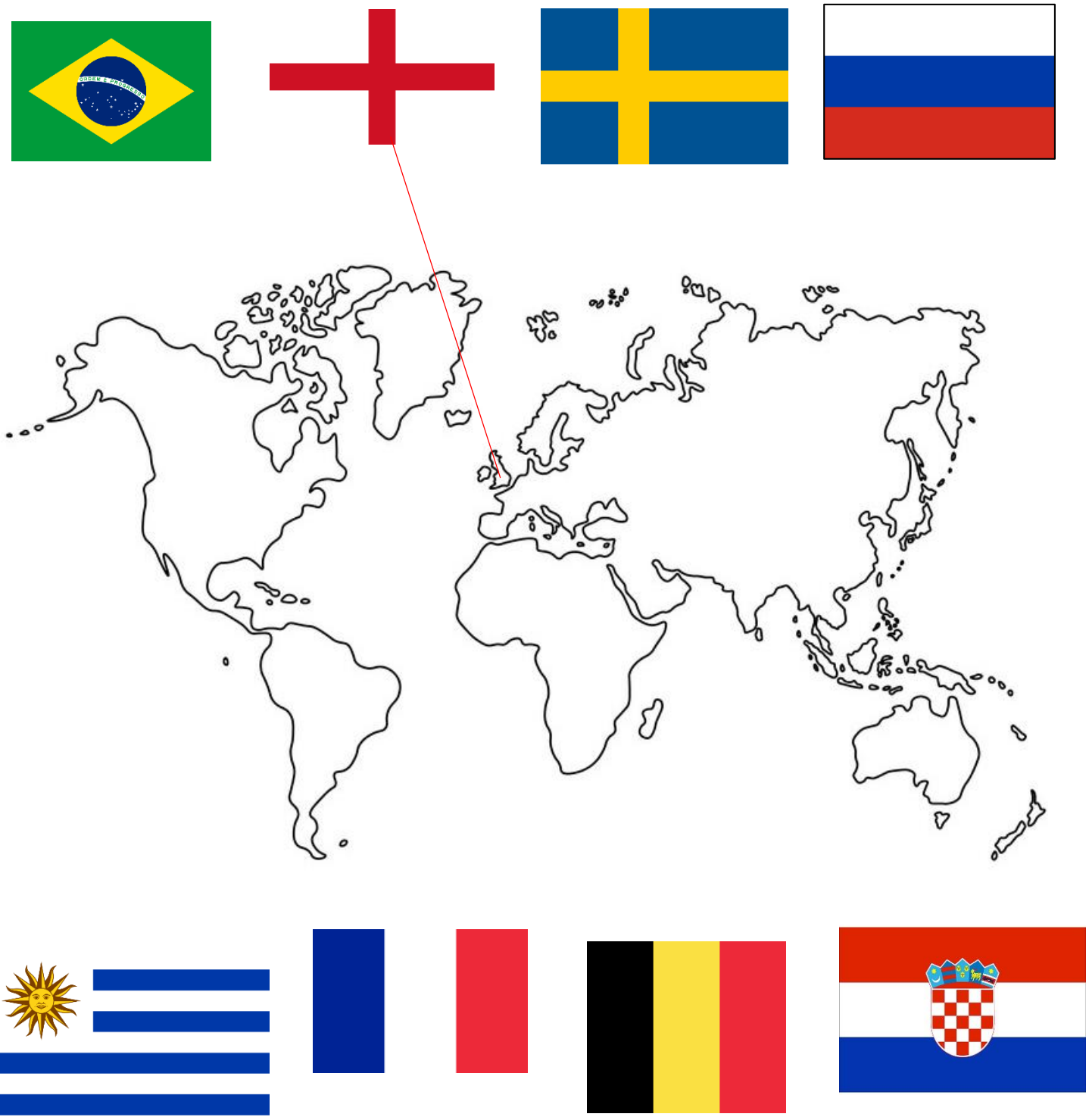

Join the flags of the 8 world cup quarter final countries to where they are on a world map. We've done one to get you started.